Educandário Esperança

Entidade Mantenedora: SEAMB
Sociedade Espírita Albertino Marques Barreto
CNPJ: 162.426.20/0001-77

ALUNO(A):_____

DATA: BRUMADO, _____DE _____DE _____

TAREFA DE CASA

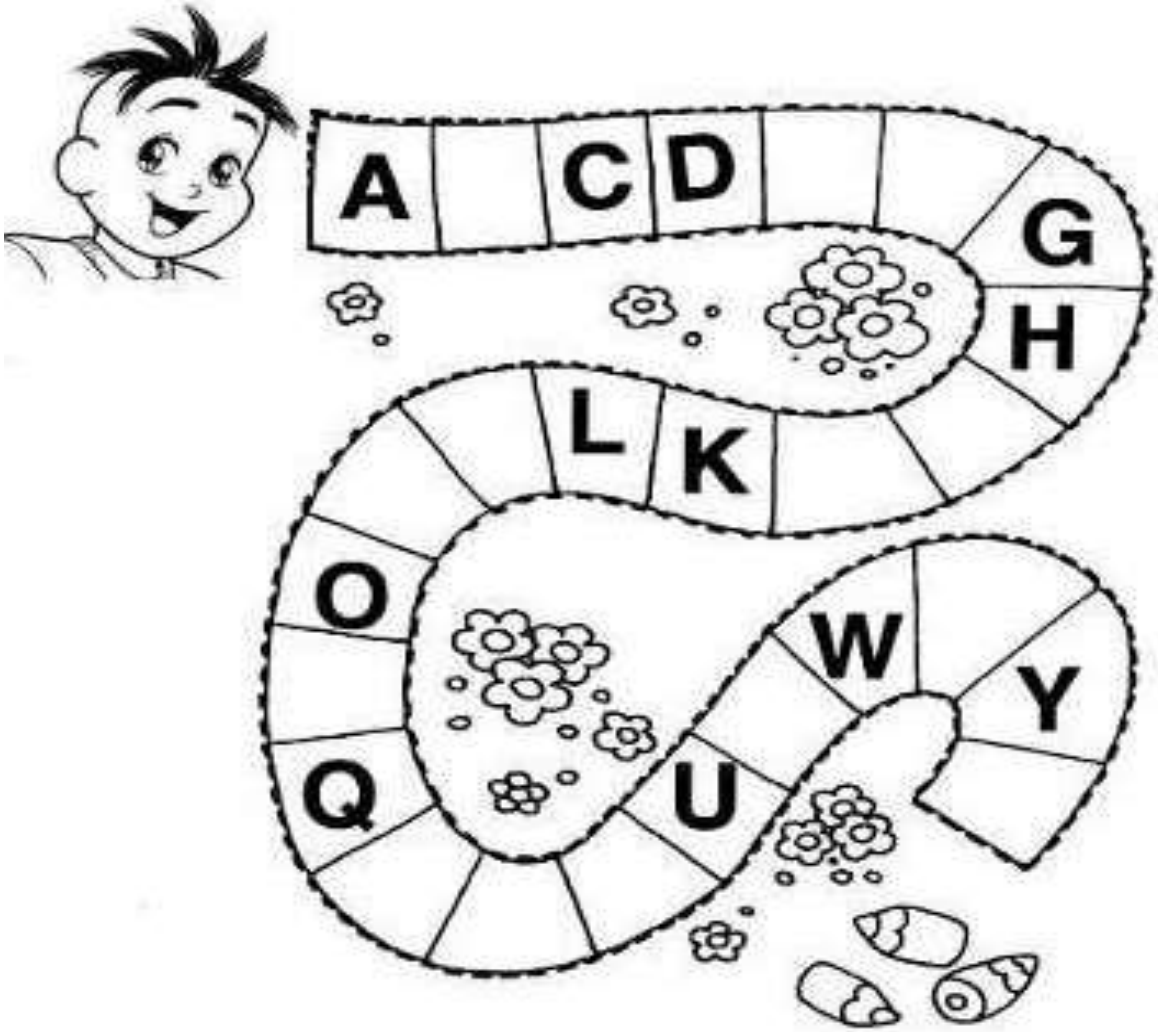

- COMPLETE A TRILHA ESCREVENDO AS LETRAS QUE FALTAM.

Educandário Esperança

Entidade Mantenedora: SEAMB
Sociedade Espírita Albertino Marques Barreto
CNPJ: 162.426.20/0001-77

ALUNO(A): _____

DATA: BRUMADO, _____ ***DE*** _____ ***DE*** _____

TAREFA DE CASA

CONTE OS DESENHOS

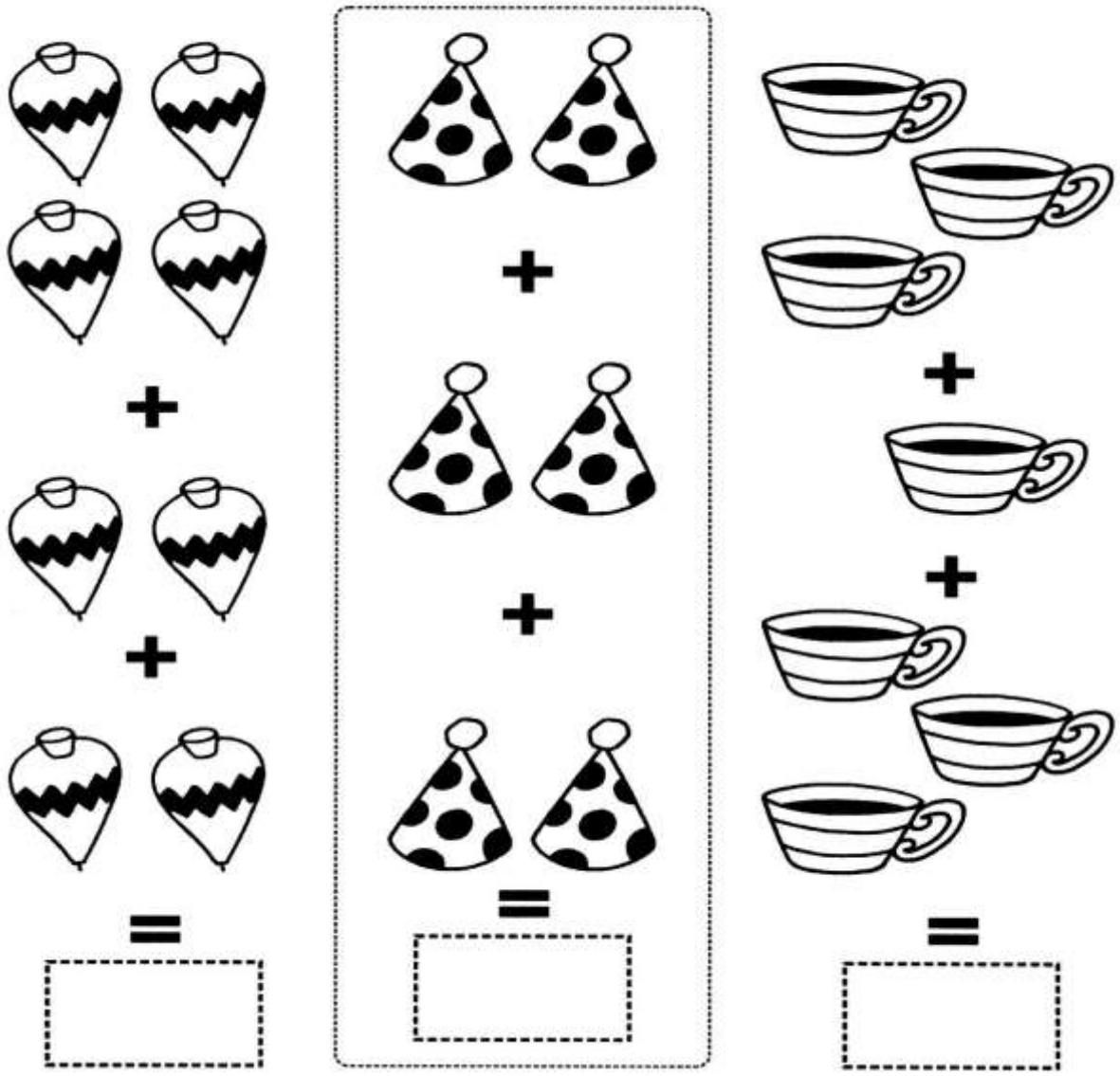

Entidade Mantenedora: SEAMB
Sociedade Espírita Albertino Marques Barreto
CNPJ: 162.426.20/0001-77

ALUNO(A):_____

DATA: BRUMADO, _____DE _____DE _____

TAREFA DE CASA

VAMOS RESOLVER?

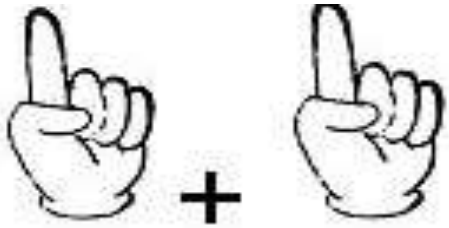

_____

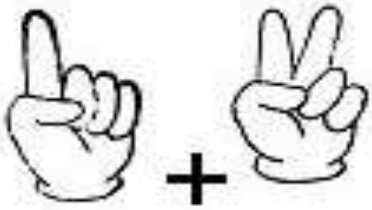

_____

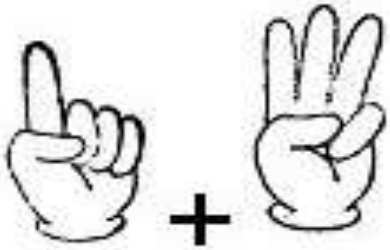

_____

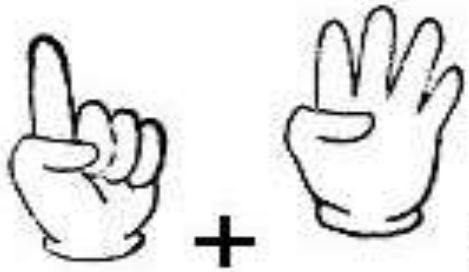

_____

Educandário Esperança

Entidade Mantenedora: SEAMB
Sociedade Espírita Albertino Marques Barreto
CNPJ: 162.426.20/0001-77

ALUNO(A):_____

DATA: BRUMADO, _____DE _____DE _____

TAREFA DE CASA

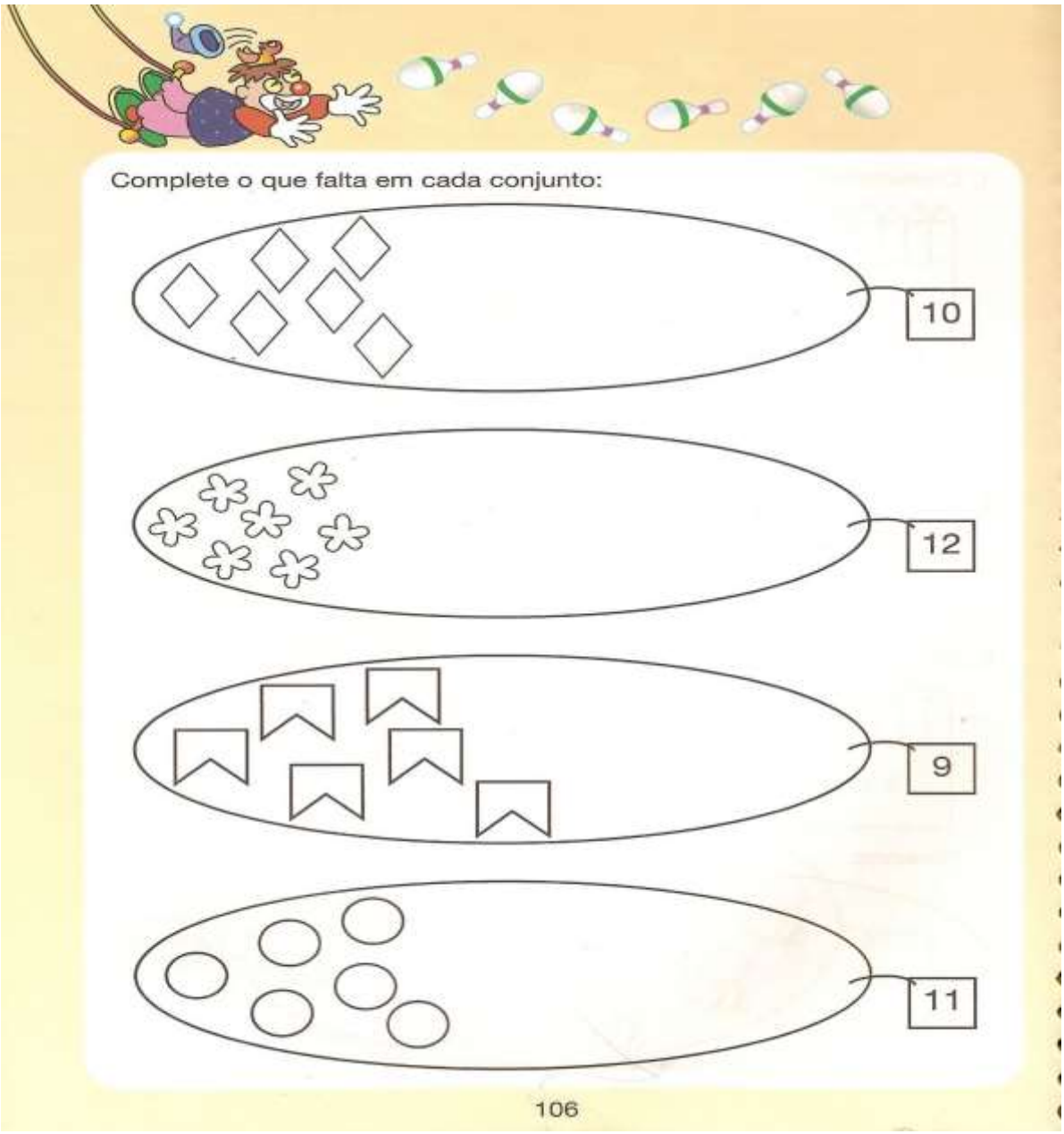